THE PYTHAGOREAN THEOREM – FINDING THE HYPOTENUSE

❑ *THE RIGHT TRIANGLE*

An angle of 90° is called a ***right angle***, and when two things meet at a right angle, we say they are ***perpendicular***. For example, the angle between a flagpole and the ground is 90°, and so the flagpole is perpendicular to the ground.

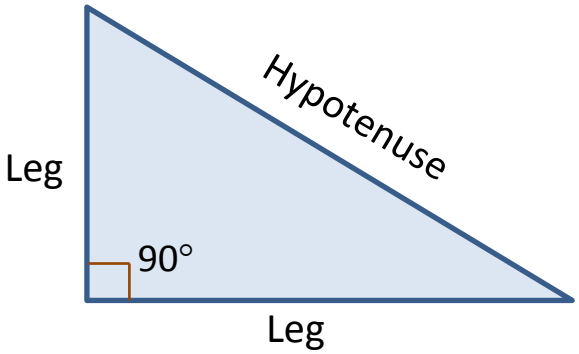

If we have a *triangle* with a 90° angle in it, we call the triangle a ***right triangle***. The two sides which form the right angle (90°) are called the ***legs*** of the right triangle, and the side opposite the right angle is called the ***hypotenuse***. Is it clear that the hypotenuse is always the longest side of the right triangle?

❑ *THE PYTHAGOREAN THEOREM*

Ancient civilizations discovered that a triangle with sides 5, 12, and 13 (whether the unit of measurement was inches, cubits, or anything) would always be a right triangle — that is, a triangle with a 90° angle in it. [Note that the hypotenuse must be the side of length 13.] But what if just the two legs are known? Is there a way to calculate the length of the hypotenuse? The answer is yes, and the formula dates back to 500 BC, the time of Pythagoras.

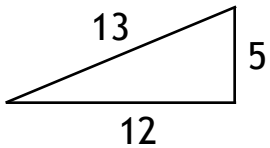

A Classic Right Triangle

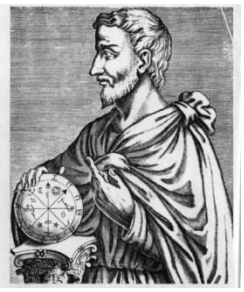

To discover this formula, let's rewrite the three sides of the above right triangle:

leg = 5 leg = 12 hypotenuse = 13

Since $5 + 12 \neq 13$, it's clear that the hypotenuse is <u>not</u> simply the sum of the two legs. [See the sidebar.]

It should be clear that it can't possibly be the case that adding the two legs gives the hypotenuse. After all, the hypotenuse is the <u>shortest</u> distance between the two corners (vertices) of the triangle, so it must be less than "going the long way" along the legs.

Here's the secret: Use the idea of <u>squaring</u>. If we square the 5, the 12, and the 13, we get

$$5^2 = \underline{25} \qquad 12^2 = \underline{144} \qquad 13^2 = \underline{169}$$

and we notice (if we're as clever as Pythagoras was!) that the <u>sum</u> of 25 and 144 is 169:

$$25 + 144 = 169$$

In other words, a triangle with sides 5, 12, and 13 forms a right triangle precisely because

$$5^2 + 12^2 = 13^2$$

Now let's try to express this relationship in words — it appears that

When you square the legs of a right triangle and add them together, you get the square of the hypotenuse.

As a formula, we can state it this way:

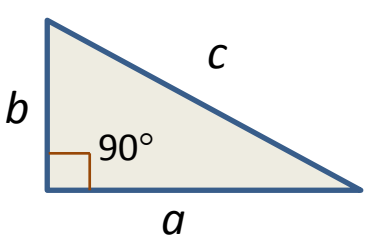

If a and b are the legs of a right triangle and c is the hypotenuse, then

$$a^2 + b^2 = c^2$$

❑ *SOLVING RIGHT TRIANGLES*

EXAMPLE 1: **The legs of a right triangle are 6 m and 8 m. Find the hypotenuse.**

Solution: We begin by writing the Pythagorean Theorem. Then we plug in the known values, and finally determine the hypotenuse of the triangle.

$a^2 + b^2 = c^2$	(the Pythagorean Theorem)
$\mathbf{6}^2 + \mathbf{8}^2 = c^2$	(substitute the known values)
$36 + 64 = c^2$	(square each leg)
$100 = c^2$	(simplify)

This last statement is called an **equation**, and states that the square of some number is 100. Well, what positive number, when squared, results in 100? A little experimentation yields the solution 10 (since $10^2 = 100$). Our conclusion is that $c = 10$, and thus,

$$\boxed{\text{The hypotenuse is 10 m}}$$

Note: The equation $100 = c^2$ has another solution: $c = -10$ [since $(-10)^2 = 100$]. But a length cannot be negative, so we discard it and keep just the positive solution.

Homework

1. In each problem, the two legs of a right triangle are given. Find the hypotenuse. Ask your teacher whether you may use a calculator.

a. 3, 4	b. 5, 12	c. 10, 24	d. 30, 16
e. 7, 24	f. 12, 16	g. 30, 40	h. 9, 40
i. 12, 35	j. 20, 21	k. 48, 55	l. 13, 84

2. In each problem, the length and width in inches of an LCD TV screen are given. Find the diagonal measure of the screen.

   a. $l = 8$, $w = 6$

   b. $l = 48$, $w = 14$

   c. $l = 48$, $w = 20$

3. In each problem, two traveling distances in miles are given. How many miles is the person from his starting point?

   a. first 9 miles North; then 40 miles West

   b. first 7 miles South; then 24 miles East

   c. first 10 miles East; then 24 miles South

   d. first 40 miles West; then 42 miles North

❑ *FINAL NOTES*

A Greek Perspective on the Right Triangle

As stated in Book I, Proposition 47, of Euclid's *Elements*:

> *"In right-angled triangles, the square on the side subtending the right angle is equal to the squares on the sides containing the right angle."*

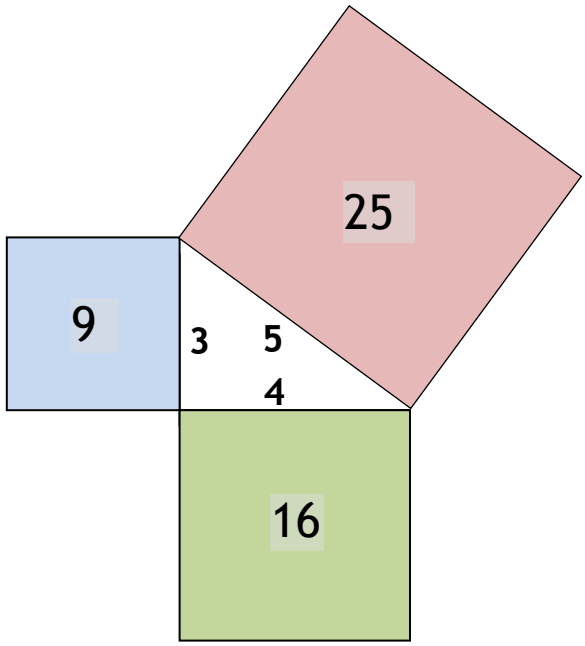

Notice that the Pythagorean Theorem is stated geometrically — it's not the algebraic formula we wrote. For example, consider the following right triangle with squares attached to each of the three sides:

The Greeks would <u>not</u> have claimed the numerical statement $3^2 + 4^2 = 5^2$, but instead that the <u>**areas** of the squares</u> attached to the legs (the 9 and the 16) add up to the <u>**area** of the square</u> attached to the hypotenuse (the 25).

Using a Right Triangle in Construction

To see if a wall is truly vertical (straight up) relative to the floor, a contractor will do something like the following: Take a board (like a two-by-four) and lean it (diagonally) against the wall from some spot on the floor. Assume that the length of the board is 9 ft, that the distance from the bottom of the board to the wall (along the floor) is 6 ft., and that the board touches the wall 7 ft. above the floor. If the floor and the wall are truly perpendicular, then the numbers 6, 7, and 9 had better satisfy the Pythagorean Theorem (thus guaranteeing a 90° angle, indicating a vertical wall):

$$6^2 + 7^2 = 36 + 49 = \mathbf{85}, \text{ whereas } 9^2 = \mathbf{81}.$$

We do NOT have a right triangle, and so the angle between the floor and the wall is NOT 90° — time for some reconstruction.

Review Problems

4. The legs of a right triangle are 15 and 36. Find the hypotenuse.

5. The legs of a right triangle are 44 and 483. Find the hypotenuse. [You may use a calculator on this one.]

6. The length and width of an LCD TV set are 42 in and 40 in. Find the diagonal measure of the screen.

7. Maria walks 7 km north and then 24 km west. How far is Maria from her starting point?

8. Why should you never argue with a 90° angle?

Solutions

1. a. 5 b. 13 c. 26 d. 34 e. 25 f. 20
g. 50 h. 41 i. 37 j. 29 k. 73 l. 85

2. a. 10 in b. 50 in c. 52 in

3. a. 41 mi b. 25 mi c. 26 mi d. 58 mi

4. 39 **5**. 485 **6**. 58 in **7**. 25 km

8. Because they're always right!